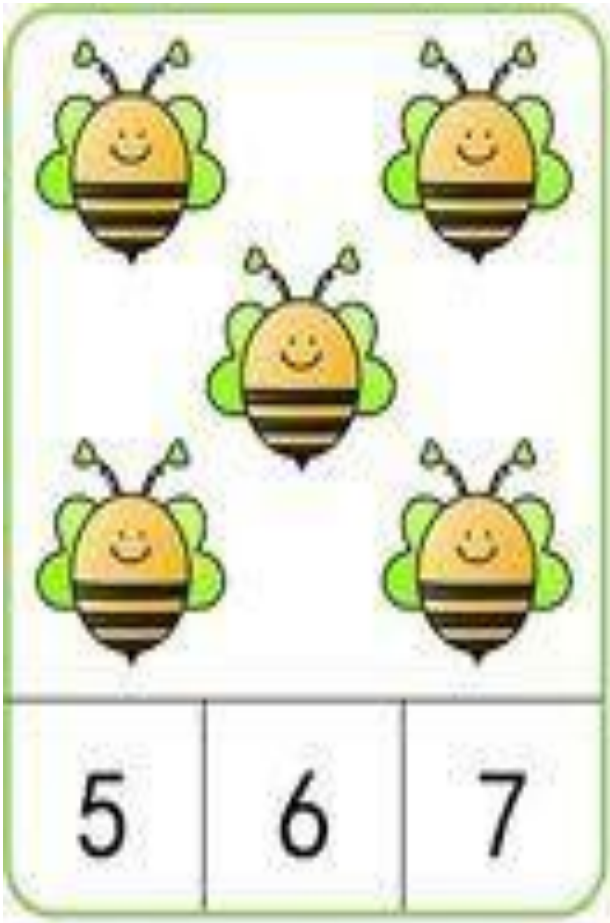

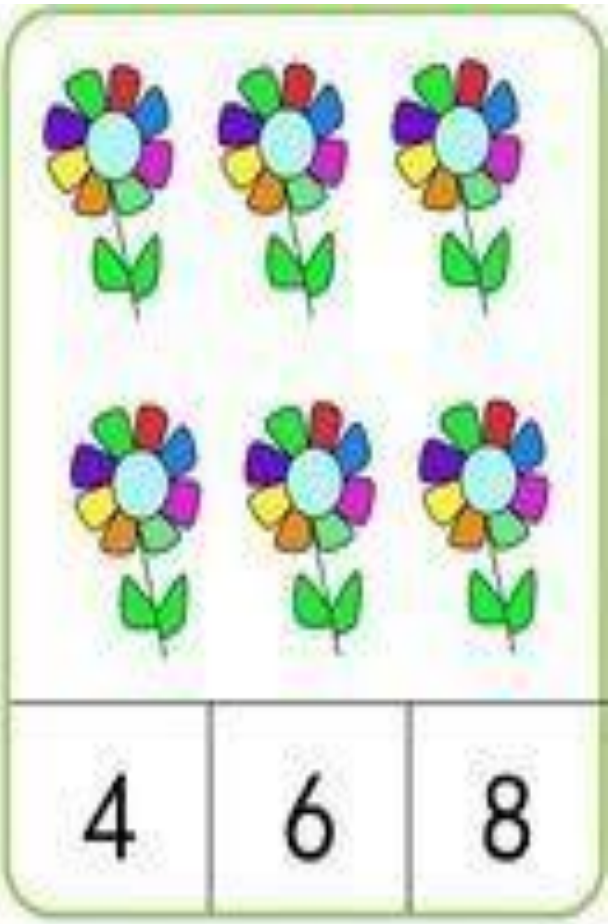

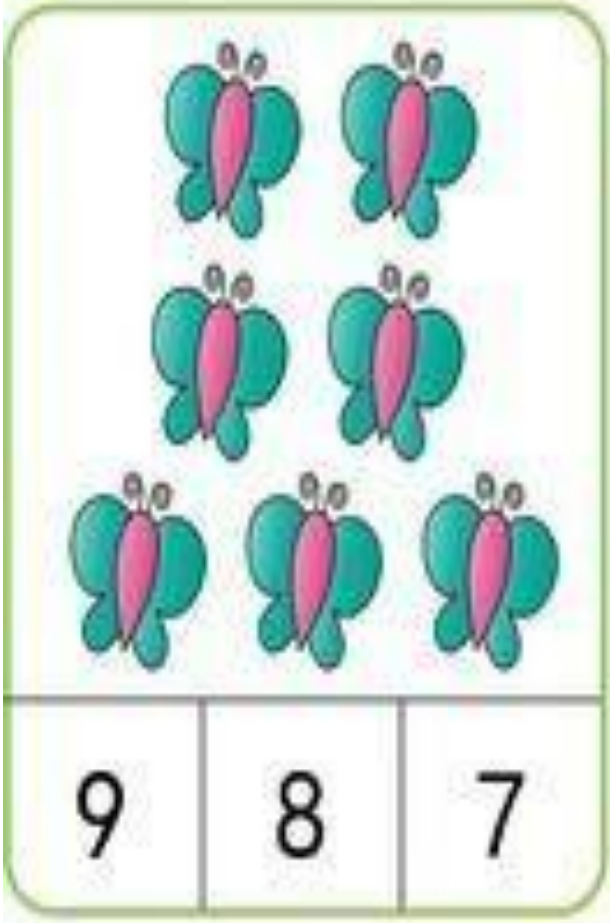

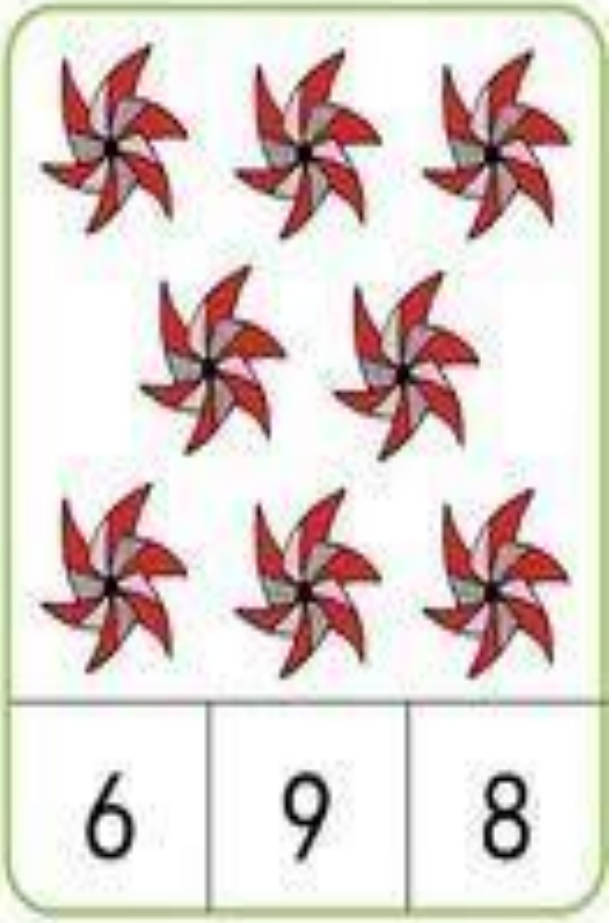

Policz i zaznacz właściwą liczbę

© Sue's Study Room 2015

Oblicz

1 + 2	= 3	1 + 3	=
2 + 2	=	2 + 3	=
3 + 2	=	3 + 3	= 6
4 + 2	=	4 + 3	=
5 + 2	=	5 + 3	=
6 + 2	=	6 + 3	=
7 + 2	=	7 + 3	=

Policz i zaznacz właściwą liczbę

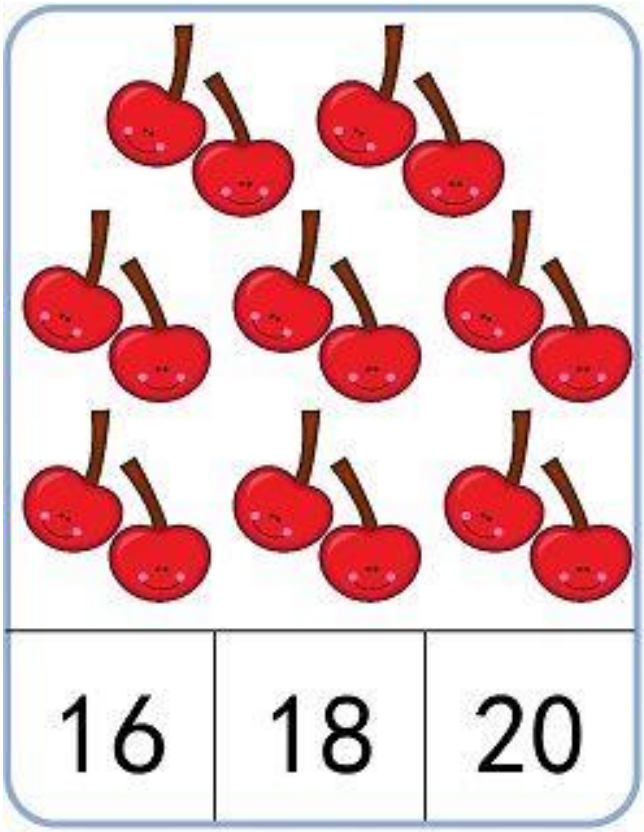

16	18	20

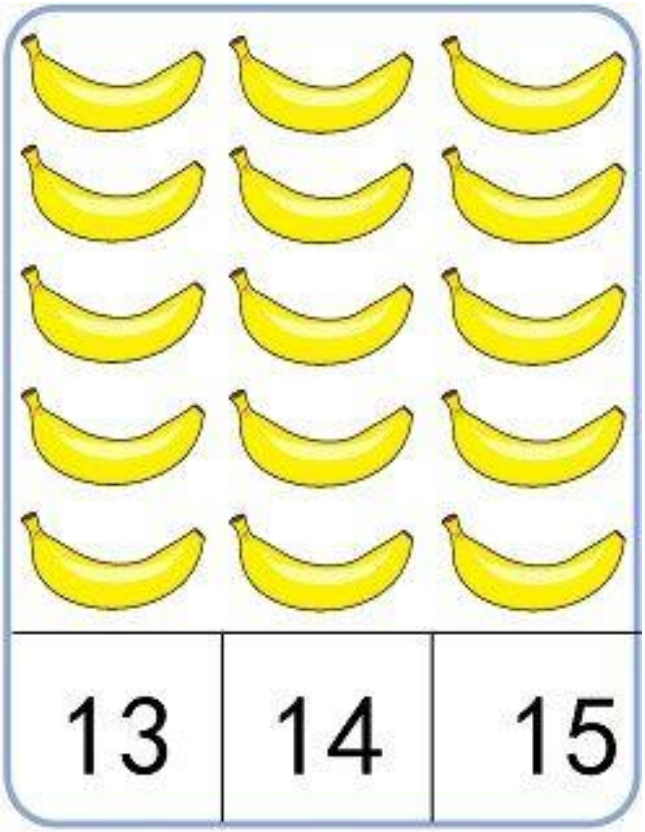

13	14	15

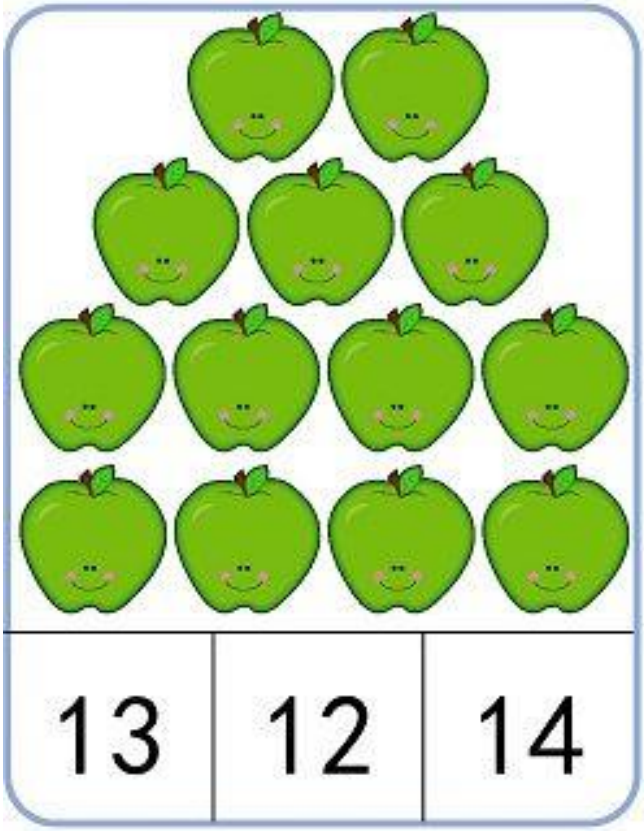

13	12	14

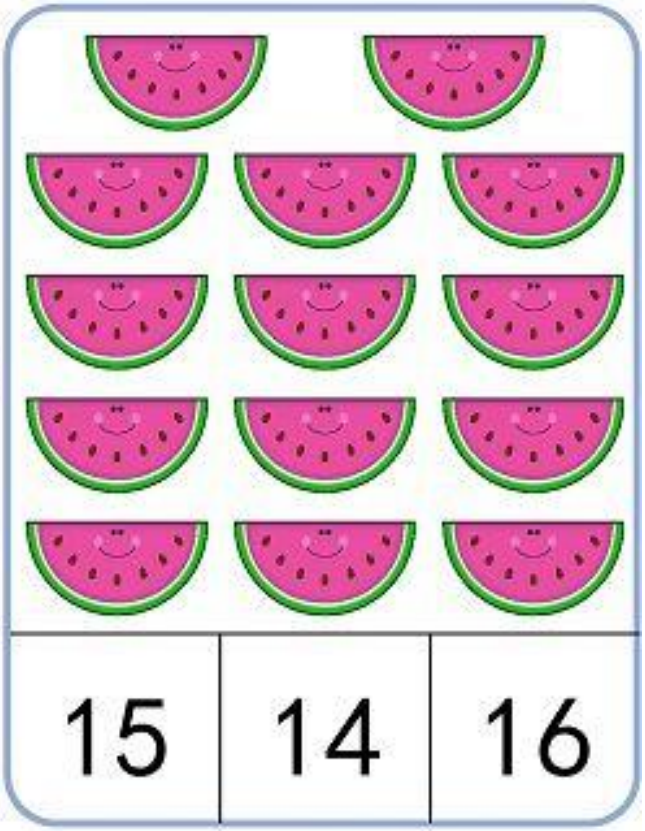

15	14	16

© Sue's Study Room 2015

6

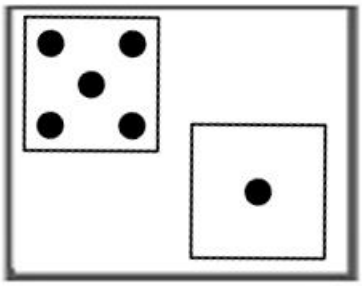

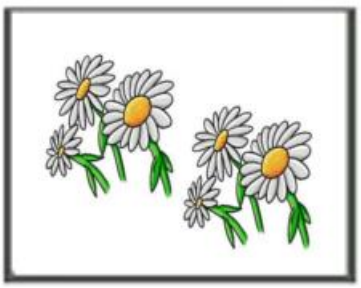

7

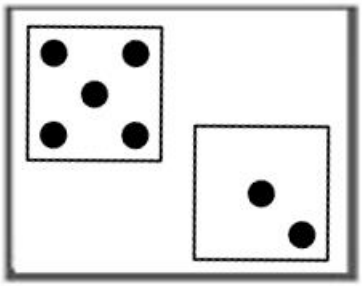

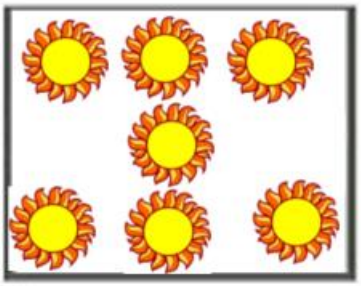

8

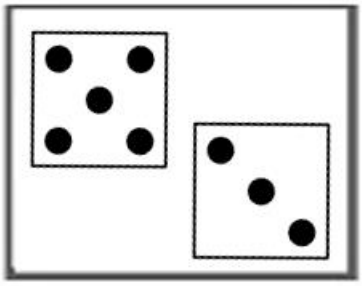

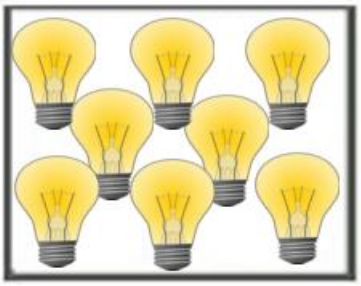

9

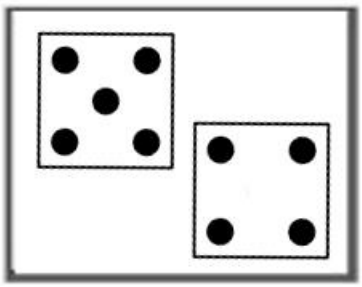

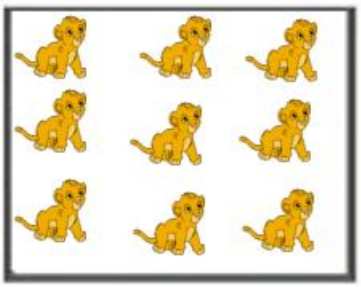

10

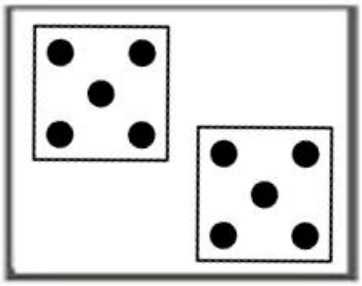

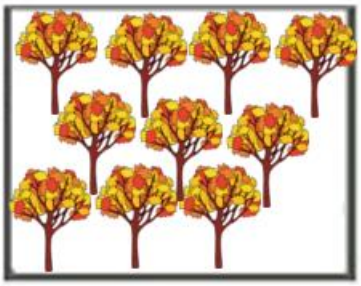

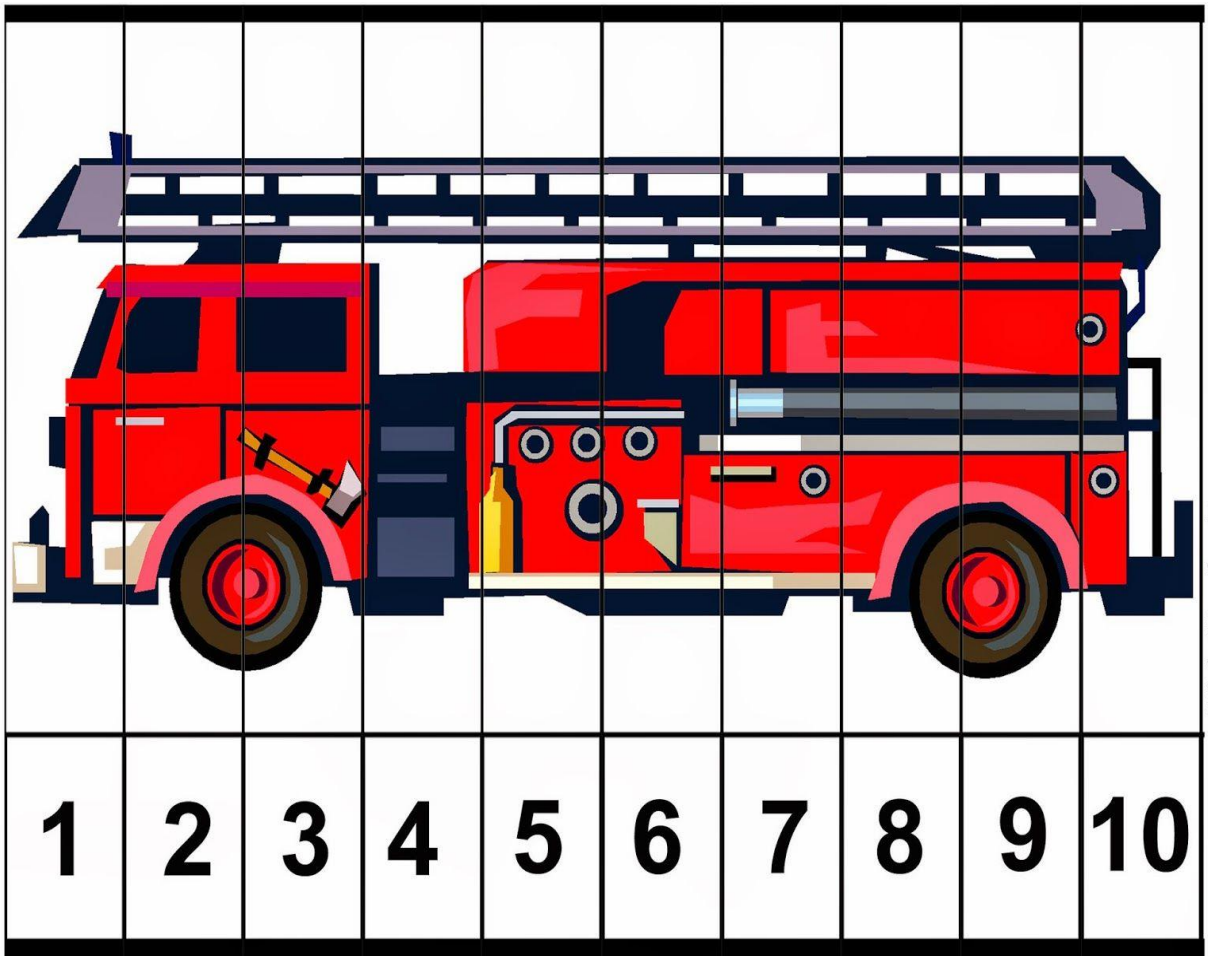

www.KidsUnder7.com

선긋기 점선을 따라 선을 그어 보세요

월 일 이름

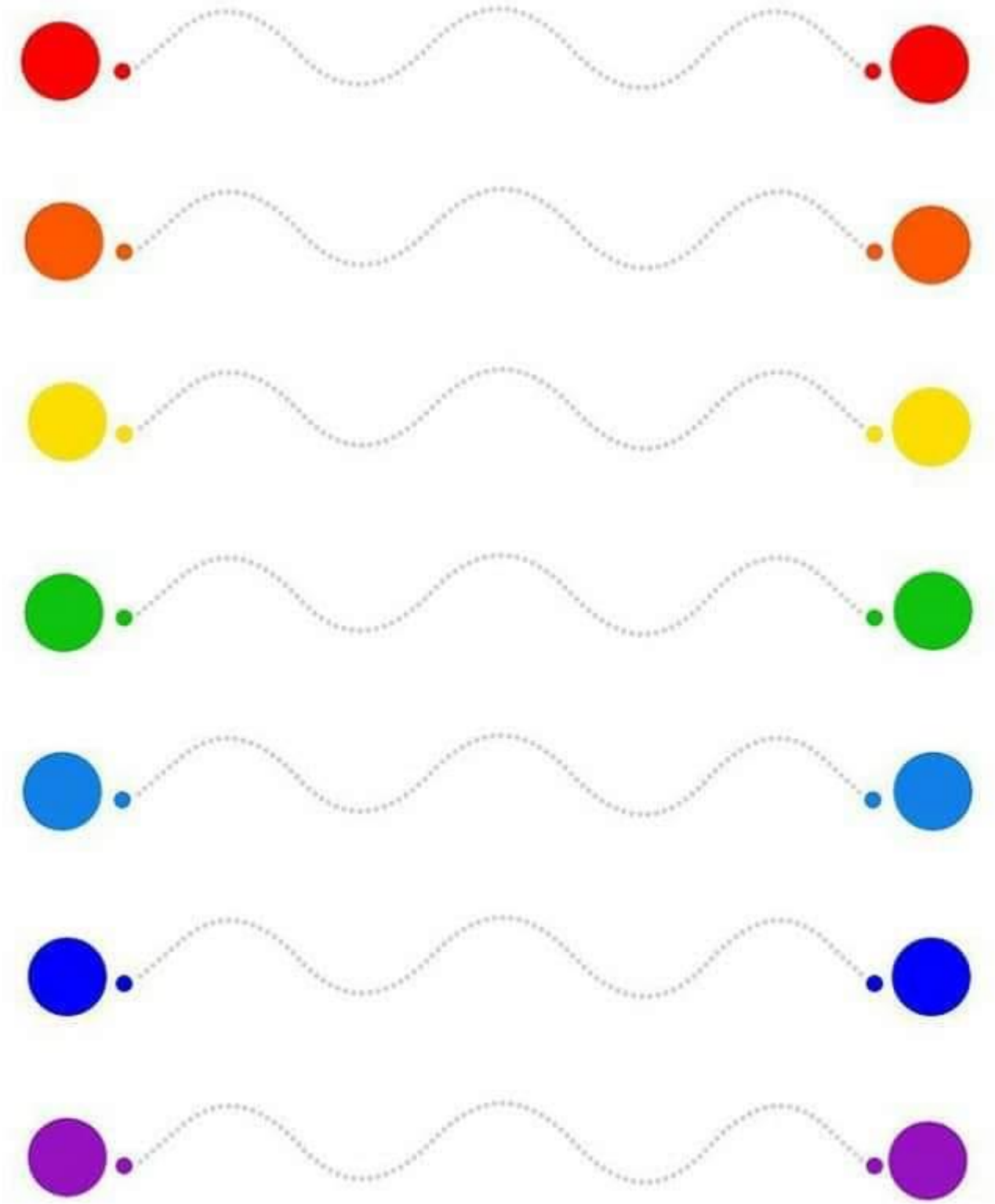

Copyright© 2016. http://funmom.tistory.com/ .All rights reserved by 편맘.

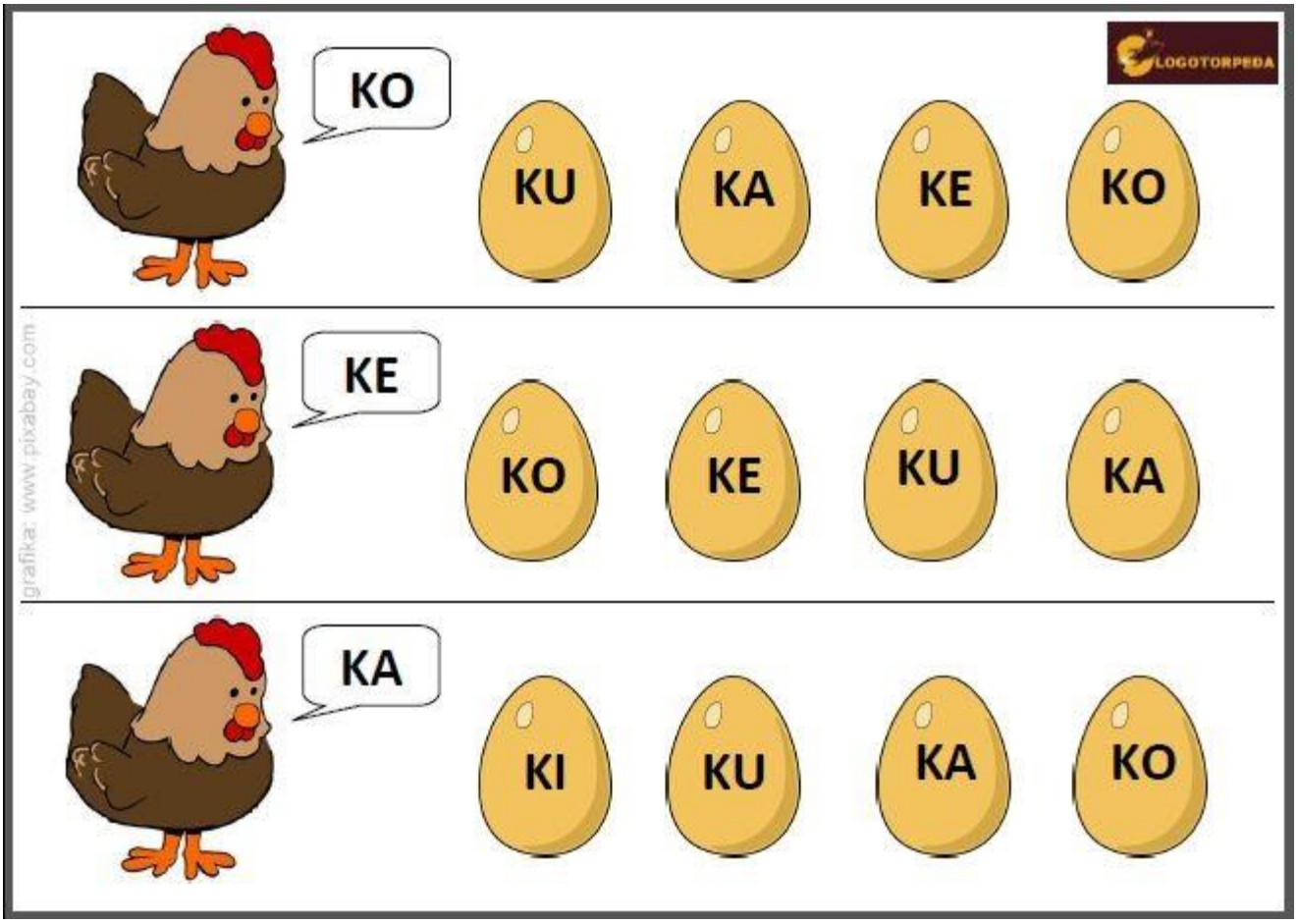
LOGOTORPEDA
KO
KU
KA
KE
KO
KE
KO
KE
KU
KA
KA
KI
KU
KA
KO
grafika: www.pixabay.com

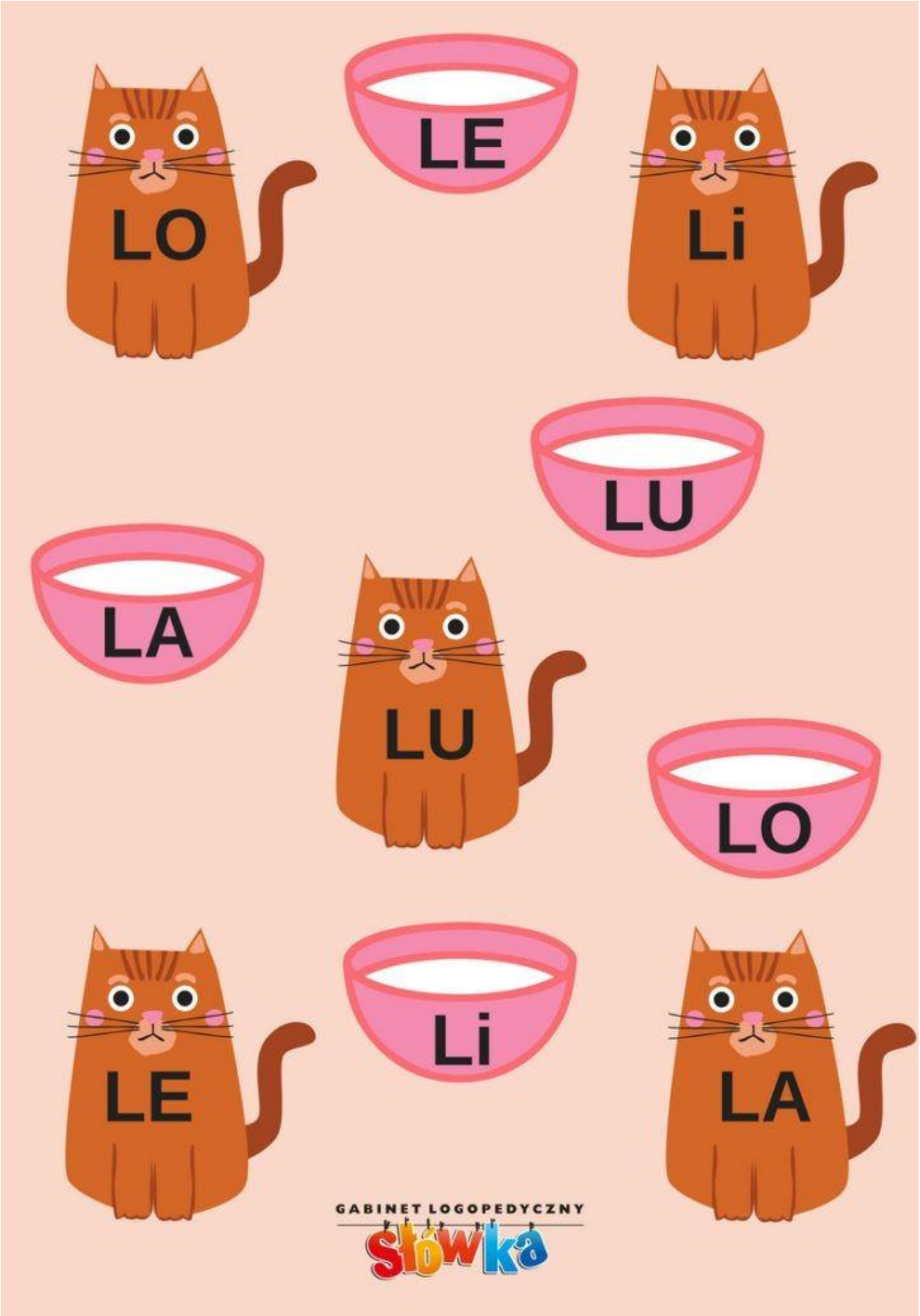

Połącz sylaby

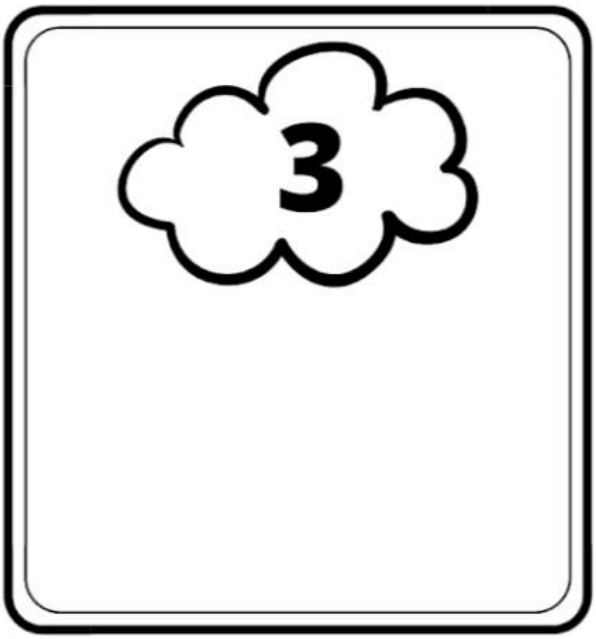

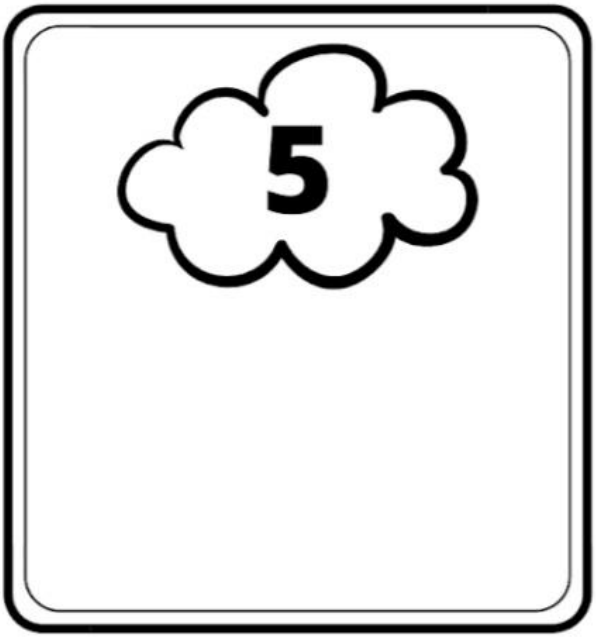

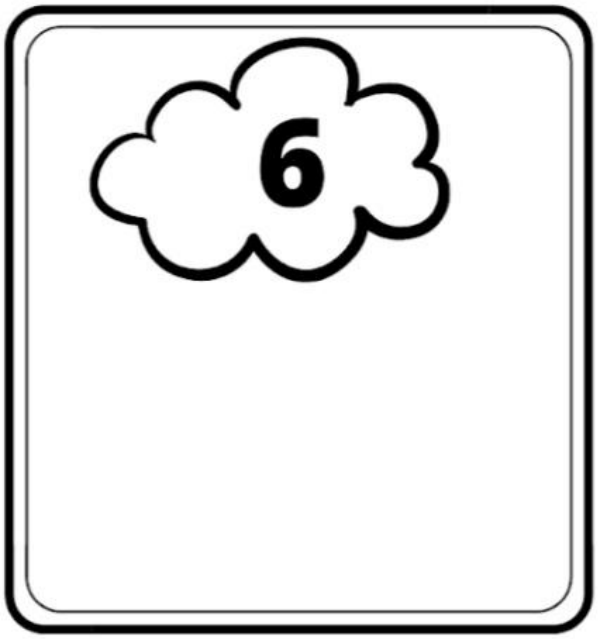

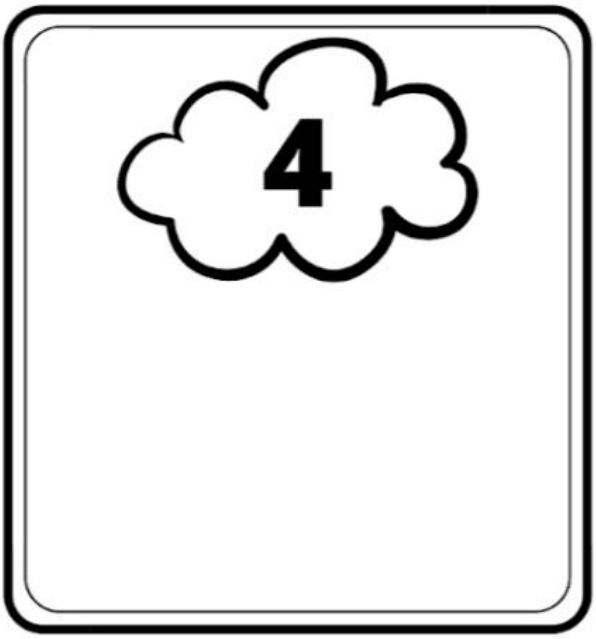

Zrób pod chmurkami tyle kropel,
ile wskazuje liczba na nich.

www.przedszkolnepomysly.pl